The Three Little Pigs Week 3

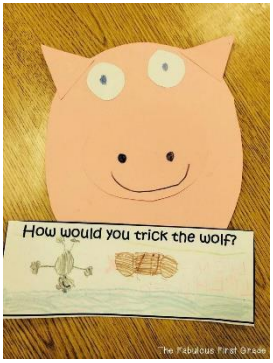

Think about how you would trick the wolf. Draw three pictures to show your ideas.

Write 3 sentences starting I can trick the wolf by….

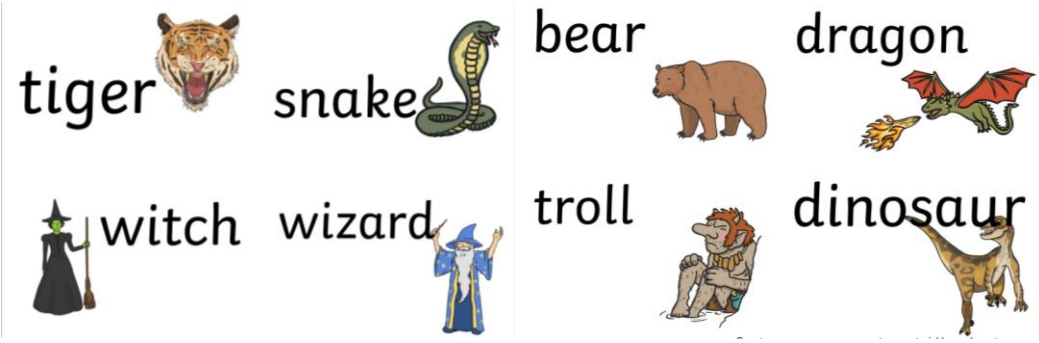

Change the baddie in the story, instead of having a big bad wolf you could have a big bad tiger, or a long scary snake. Draw your new character for the story. Here are some ideas.

Make up a new story using your new character, you can draw a new story map.

Write the new part of your story.

See if you can make a list of rhyming words

pig	stick	pot
wig	tick	got

Watch this clip on materials. https://www.bbc.co.uk/bitesize/clips/zm2jmp3

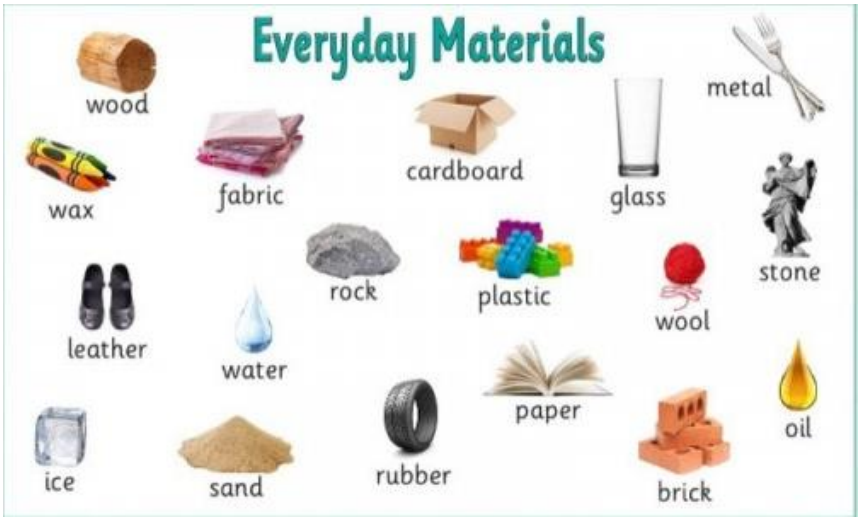

Have a look around your house and see if you can name the material that the things are made from. How many of these materials can you find? Draw the things that are made from them.

Hard	Soft

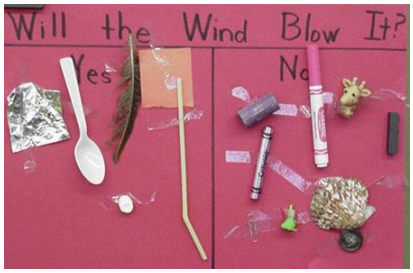

Can you find hard and soft materials?

Find out which materials you can blow and which you can't.

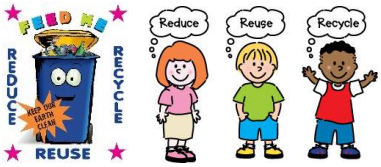

When we recycle we sort the items according to material. Watch this clip on recycling - https://www.bbc.co.uk/bitesize/clips/z9p9j6f

Make a poster about recycling telling your family why it is so important!

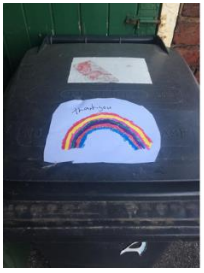

Make a sign for your recycling bin that says thank you for recycling your rubbish.

Play a game to practise your numbers.
https://www.bbc.co.uk/bitesize/topics/zjkphbk/articles/zd4b382

There are lots of maths games to play on Topmarks - https://www.topmarks.co.uk/maths-games/3-5-years/counting

See which is your favourite!

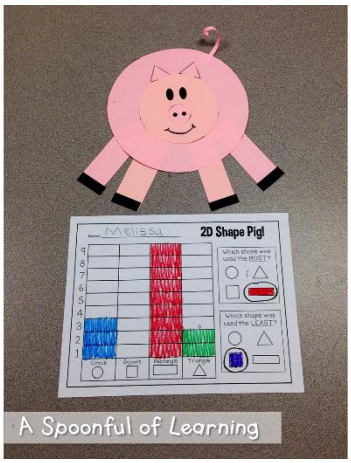

Make a shape pig and then see which shape you used the most.

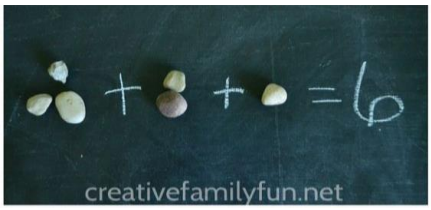

Make some number sentences with stones.

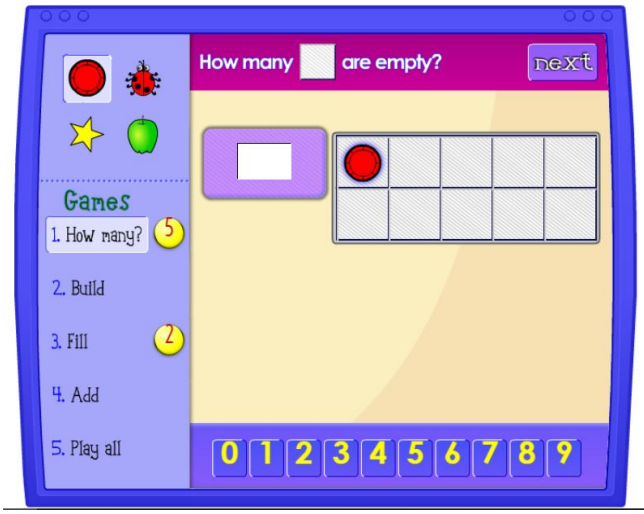

Practise your number bonds this week here - https://www.nctm.org/Classroom-Resources/Illuminations/Interactives/Ten-Frame/

Counting in twos

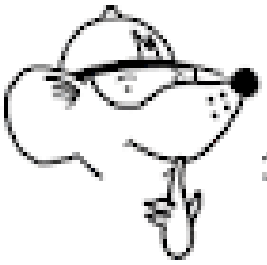

Start at 0.
Hop along two.
Colour the number you land on.
Carry on.

0	1	2	3	4	5	6
						7
						8
15	14	13	12	11	10	9
16						
17						
18	19	20	21	22	23	24

What number would come next? Can you carry the track on?

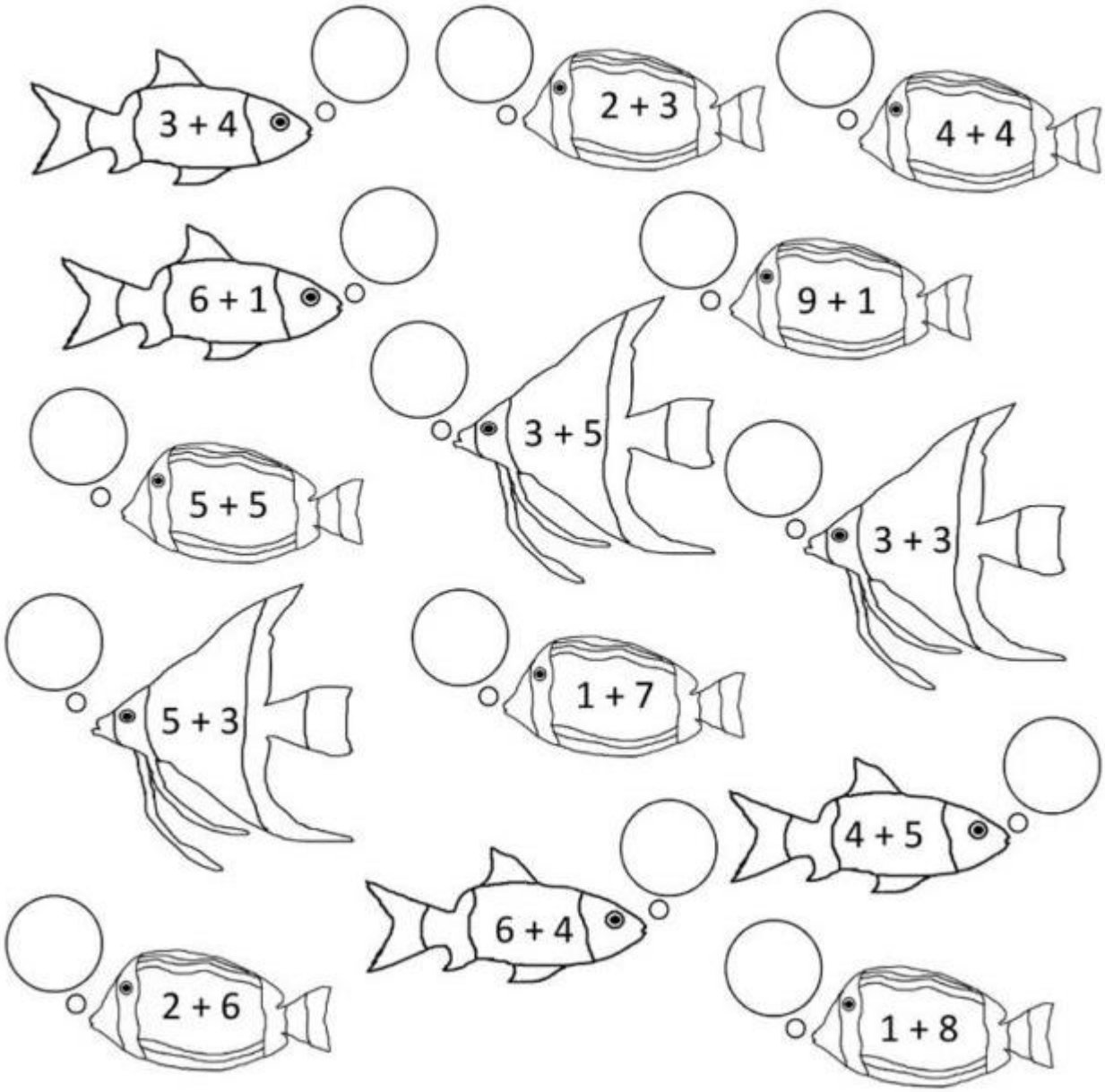

Shade the fish answers: 5 or 6 red, 7 or 8 green, 9 or 10 yellow.

Can you draw some more?